Number and Place Value

Warm-Up

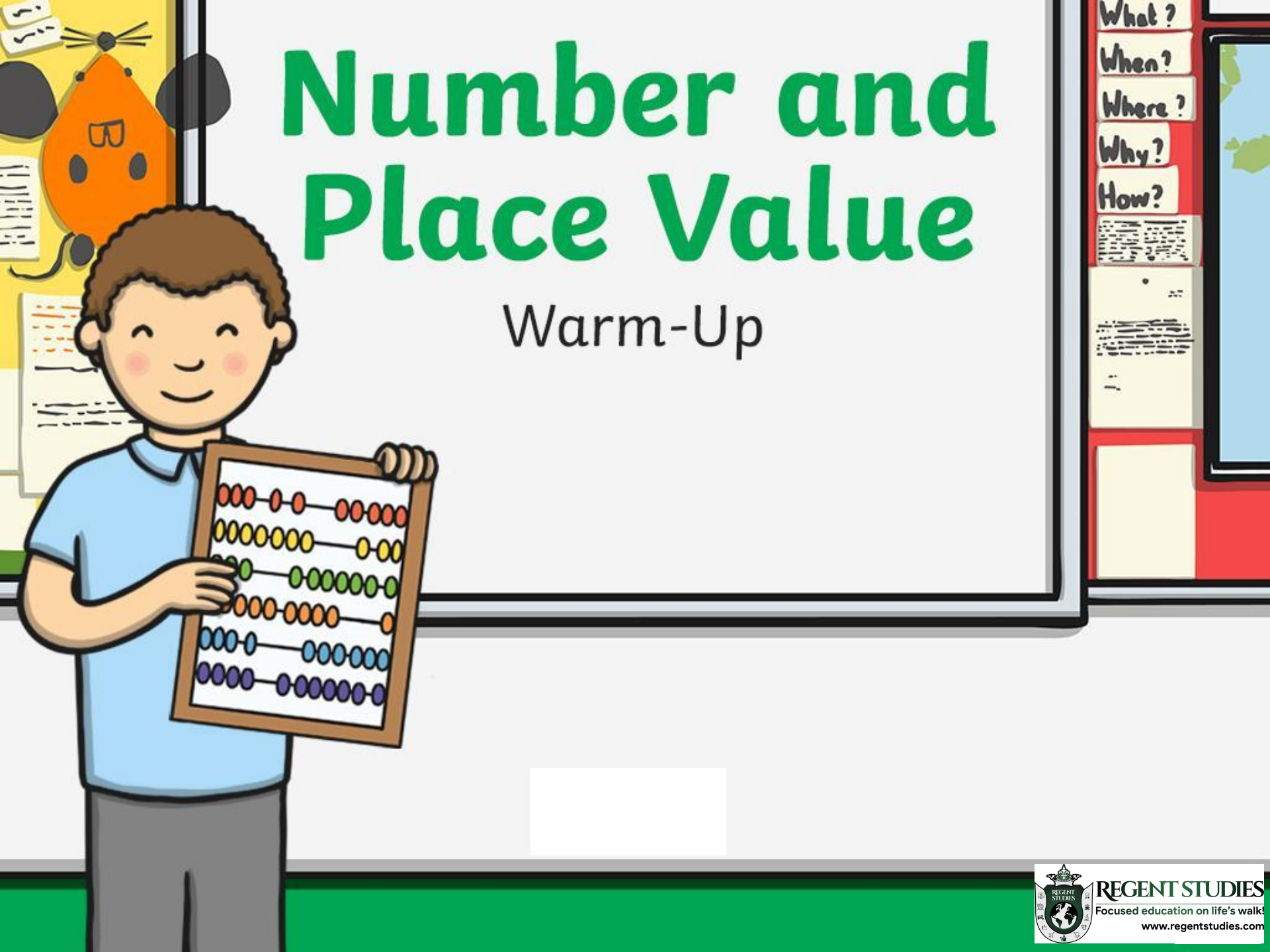

REGENT STUDIES
Focused education on life's walk!
www.regentstudies.com

Can you say this number?

76

REGENT STUDIES
Focused education on life's walk!
www.regentstudies.com

Can you say this number?

83

REGENT STUDIES
Focused education on life's walk!
www.regentstudies.com

Write the numerals to match this number.

fifty-seven

57

answer

REGENT STUDIES
Focused education on life's walk!
www.regentstudies.com

Write the numerals to match this number.

one hundred and three

103

answer

REGENT STUDIES
Focused education on life's walk!
www.regentstudies.com

Write this number in words.

13

thirteen

answer

REGENT STUDIES
Focused education on life's walk!
www.regentstudies.com

Write this number in words.

30

thirty

answer

REGENT STUDIES
Focused education on life's walk!
www.regentstudies.com

Write this number in words.

48

forty-eight

answer

REGENT STUDIES
Focused education on life's walk!
www.regentstudies.com

Which numbers come next?

10, 12, 14, 16 , 18

answer

REGENT STUDIES
Focused education on life's walk!
www.regentstudies.com

Which numbers come next?

0, 3, 6, 9, 12

answer

REGENT STUDIES
Focused education on life's walk!
www.regentstudies.com

Which number is greatest?

36

68

answer

REGENT STUDIES
Focused education on life's walk!
www.regentstudies.com

Which number is greatest?

59

45

answer

REGENT STUDIES
Focused education on life's walk!
www.regentstudies.com

Which number is greatest?

78

87

answer

REGENT STUDIES
Focused education on life's walk!
www.regentstudies.com

Use the cards to make all of the 2-digit numbers you can that are less than 30.

1 3 5 8

answer

13, 15, 18

REGENT STUDIES
Focused education on life's walk!
www.regentstudies.com

Use the cards to make all of the 2-digit numbers you can that are greater than 50.

1 3 5 8

answer

51, 53, 58, 81, 83, 85

REGENT STUDIES
Focused education on life's walk!
www.regentstudies.com

Aneesha has these coins in her purse:

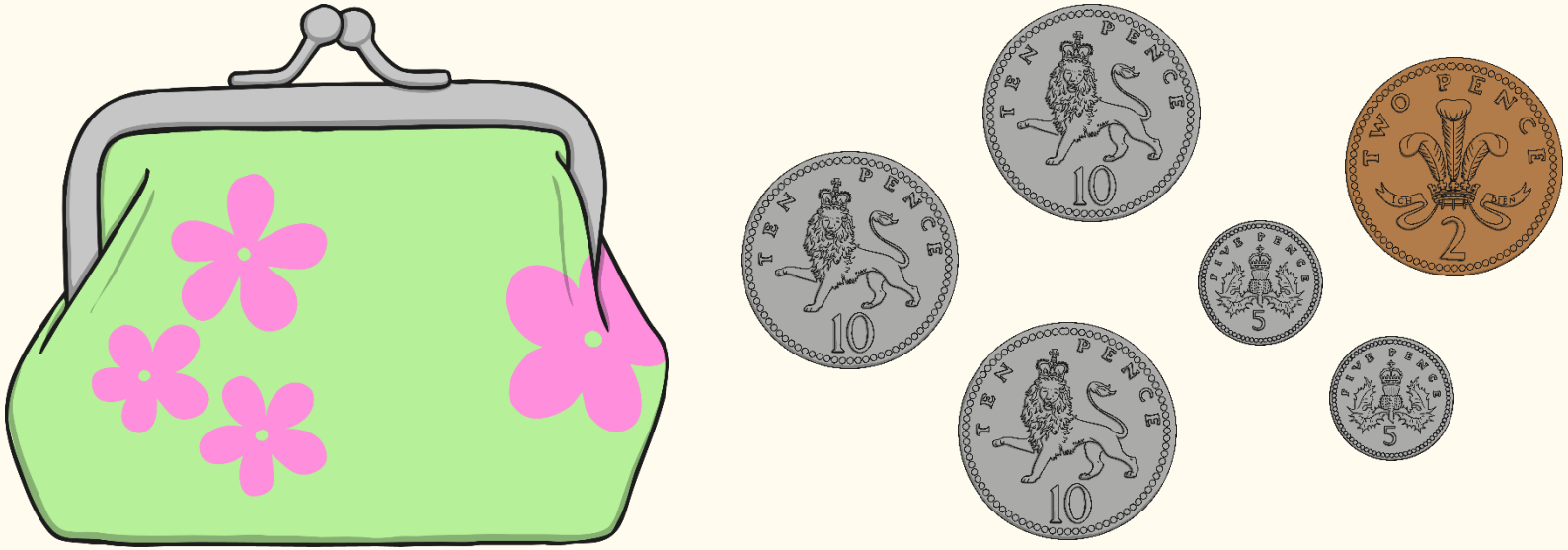

How much does she have in total?

42p

answer

REGENT STUDIES
Focused education on life's walk!
www.regentstudies.com

How can you make the total in the purse, using only 2p, 5p and 10p coins?

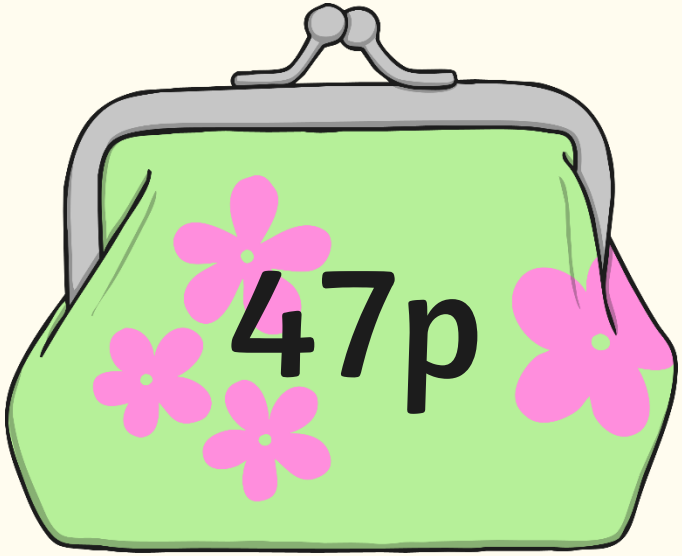

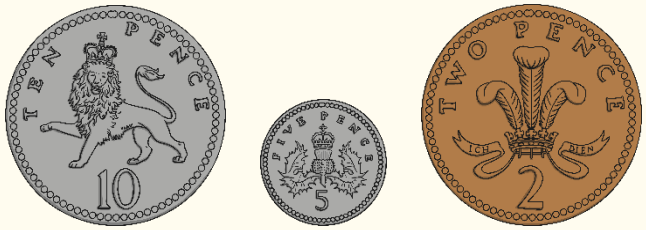

Use the smallest number of coins possible.

answer

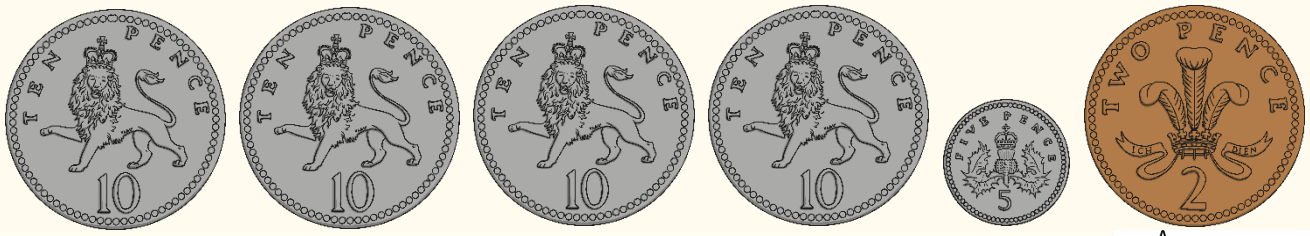

REGENT STUDIES
Focused education on life's walk!
www.regentstudies.com

Which number is the arrow pointing to?

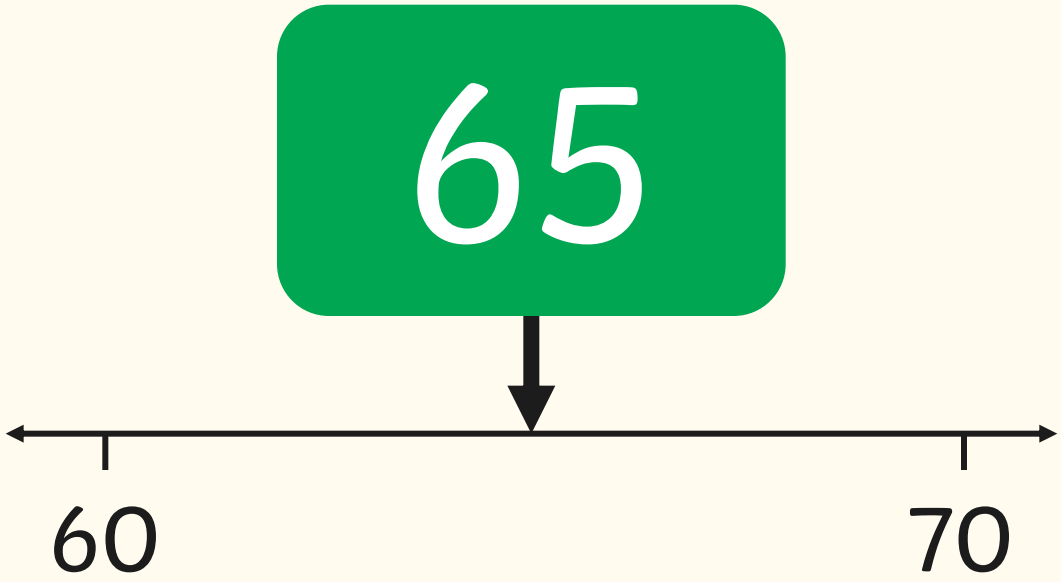

answer

REGENT STUDIES
Focused education on life's walk!
www.regentstudies.com

Which number is the arrow pointing to?

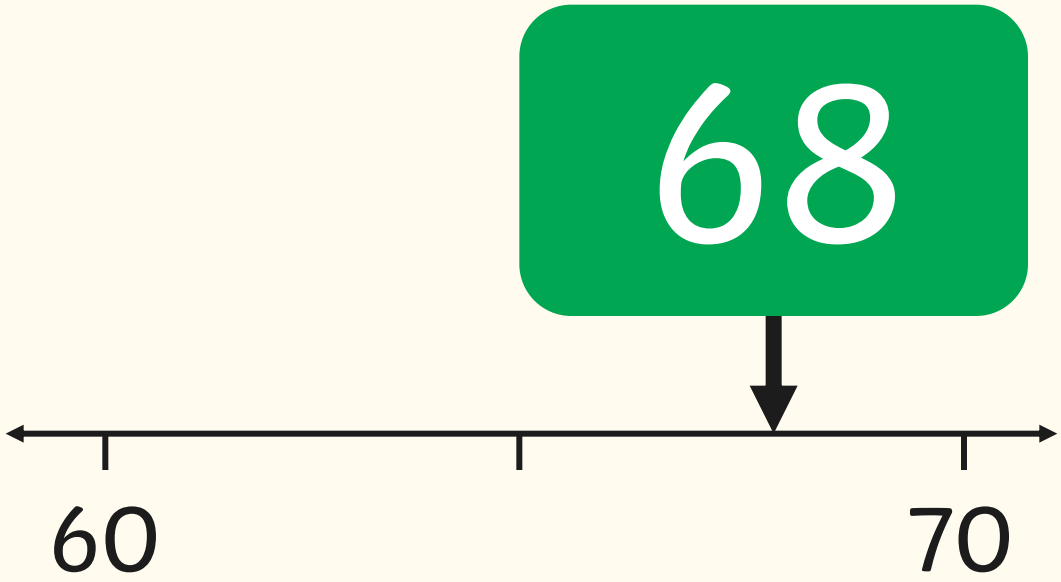

answer

REGENT STUDIES
Focused education on life's walk!
www.regentstudies.com

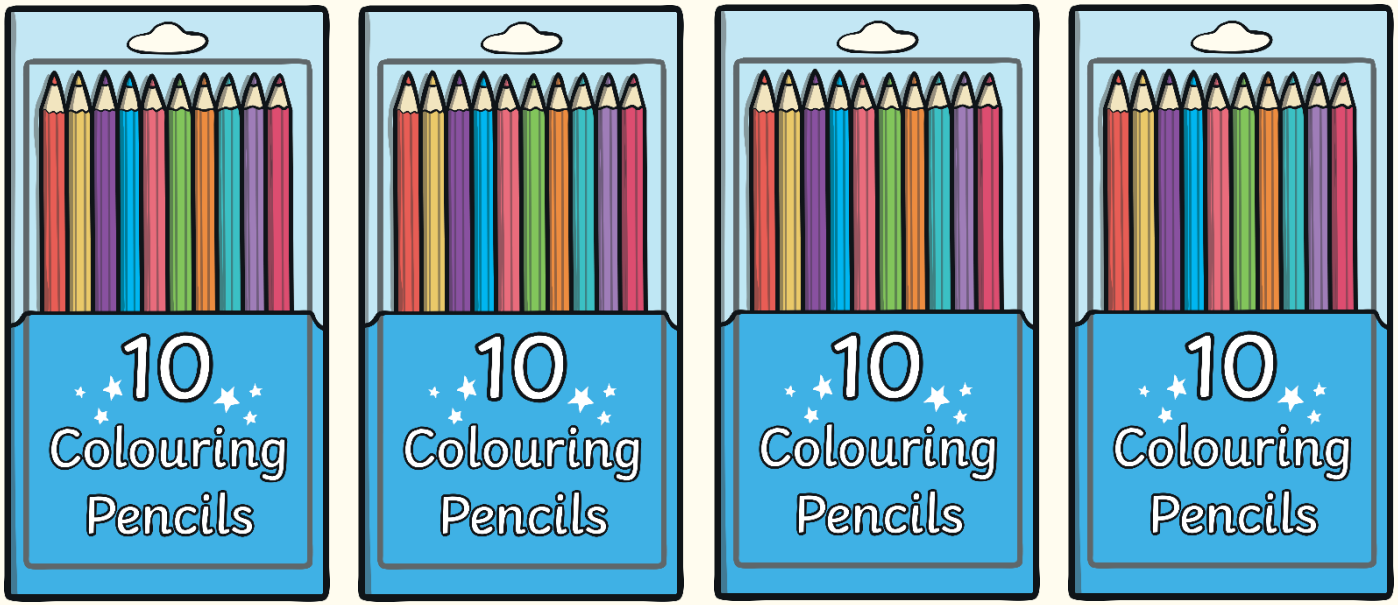

There are ten pencils in each pack.
Jayden and Ellie-Mae share the pencils equally.

How many do they each get?

20

answer

REGENT STUDIES
Focused education on life's walk!
www.regentstudies.com

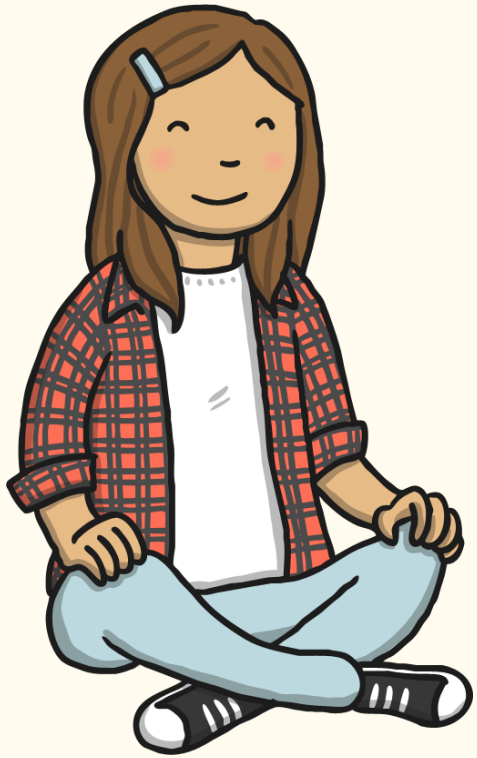

I'm thinking of a number. My number has three tens and five ones. What is my number?

35

answer

REGENT STUDIES
Focused education on life's walk!
www.regentstudies.com

I'm thinking of a number. My number has six tens and three ones. What is my number?

63

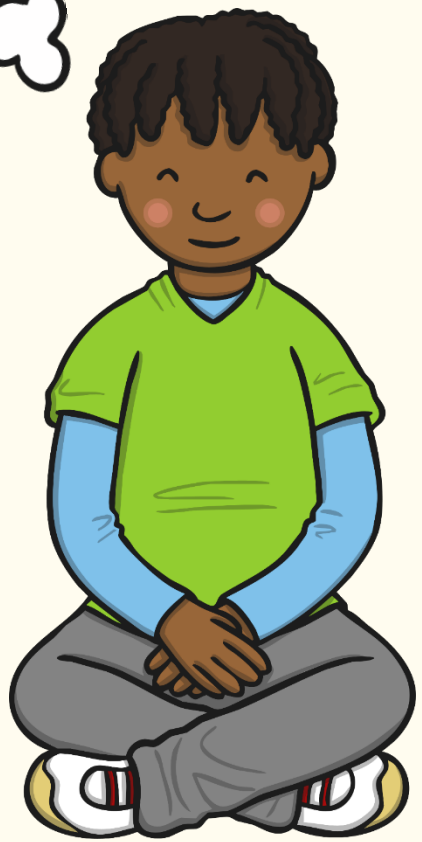

answer

REGENT STUDIES
Focused education on life's walk!
www.regentstudies.com

I'm thinking of a number.
My number is the greatest even number before 59.
What is my number?

58

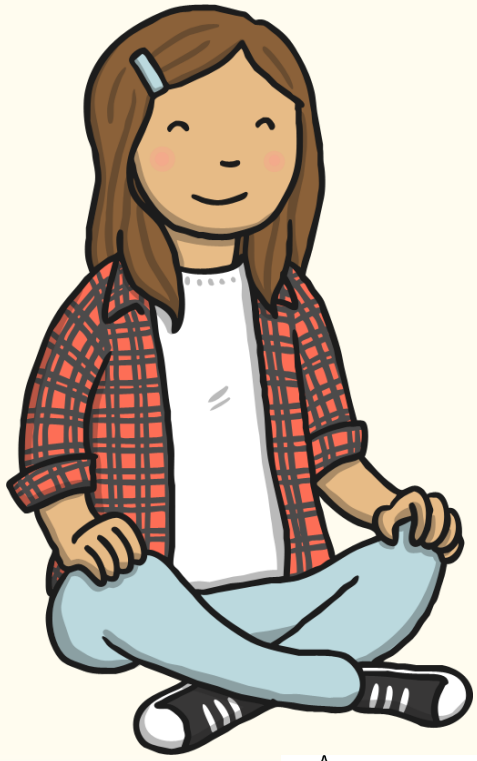

answer

REGENT STUDIES
Focused education on life's walk!
www.regentstudies.com

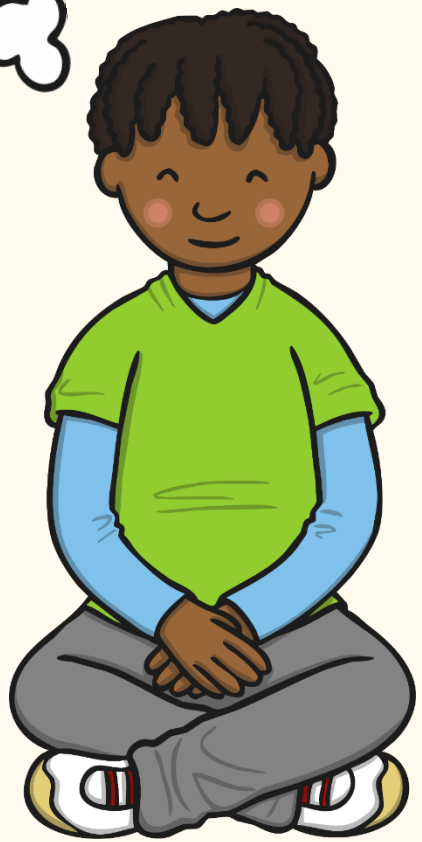

I'm thinking of a number.
My number is the greatest
odd number before 70.
What is my number?

69

answer

REGENT STUDIES
Focused education on life's walk!
www.regentstudies.com

Which number could you add to make the number sentence correct?

$$? < 50$$

any numbers between 0 and 49

answers

REGENT STUDIES
Focused education on life's walk!
www.regentstudies.com

Which number could you add to make the number sentence correct?

? > 30

any number bigger than 30

answers

REGENT STUDIES
Focused education on life's walk!
www.regentstudies.com

Use < or > to make the number sentence correct.

31 < 57

answers

REGENT STUDIES
Focused education on life's walk!
www.regentstudies.com

Use < or > to make the number sentence correct.

42 > 17

answers

REGENT STUDIES
Focused education on life's walk!
www.regentstudies.com

Put these numbers in order on the number line.

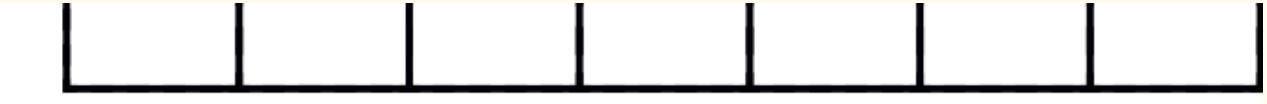

19 22 17

15 21

answer

REGENT STUDIES
Focused education on life's walk!
www.regentstudies.com

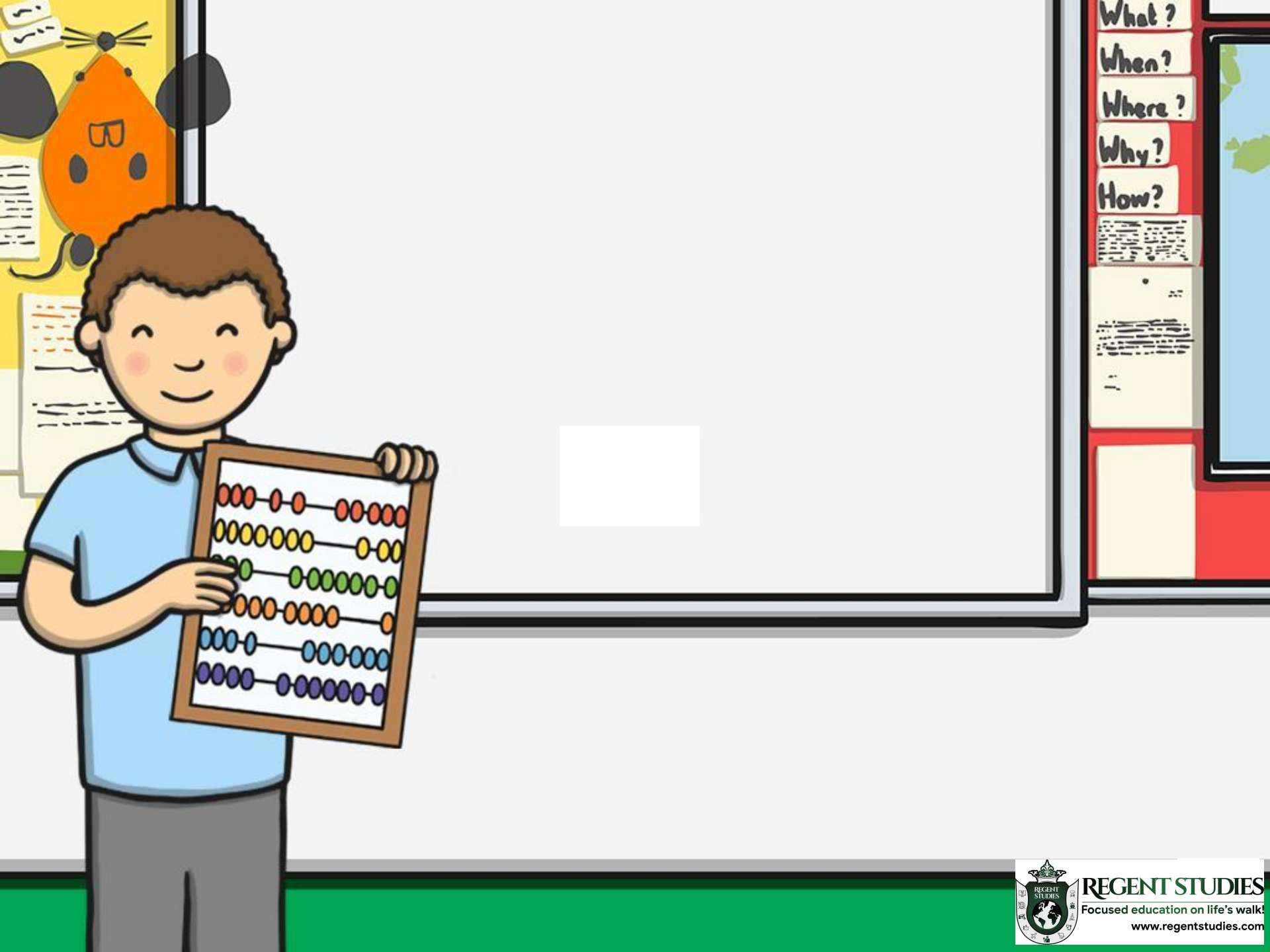

REGENT STUDIES
Focused education on life's walk!
www.regentstudies.com